Arkusz nr 4

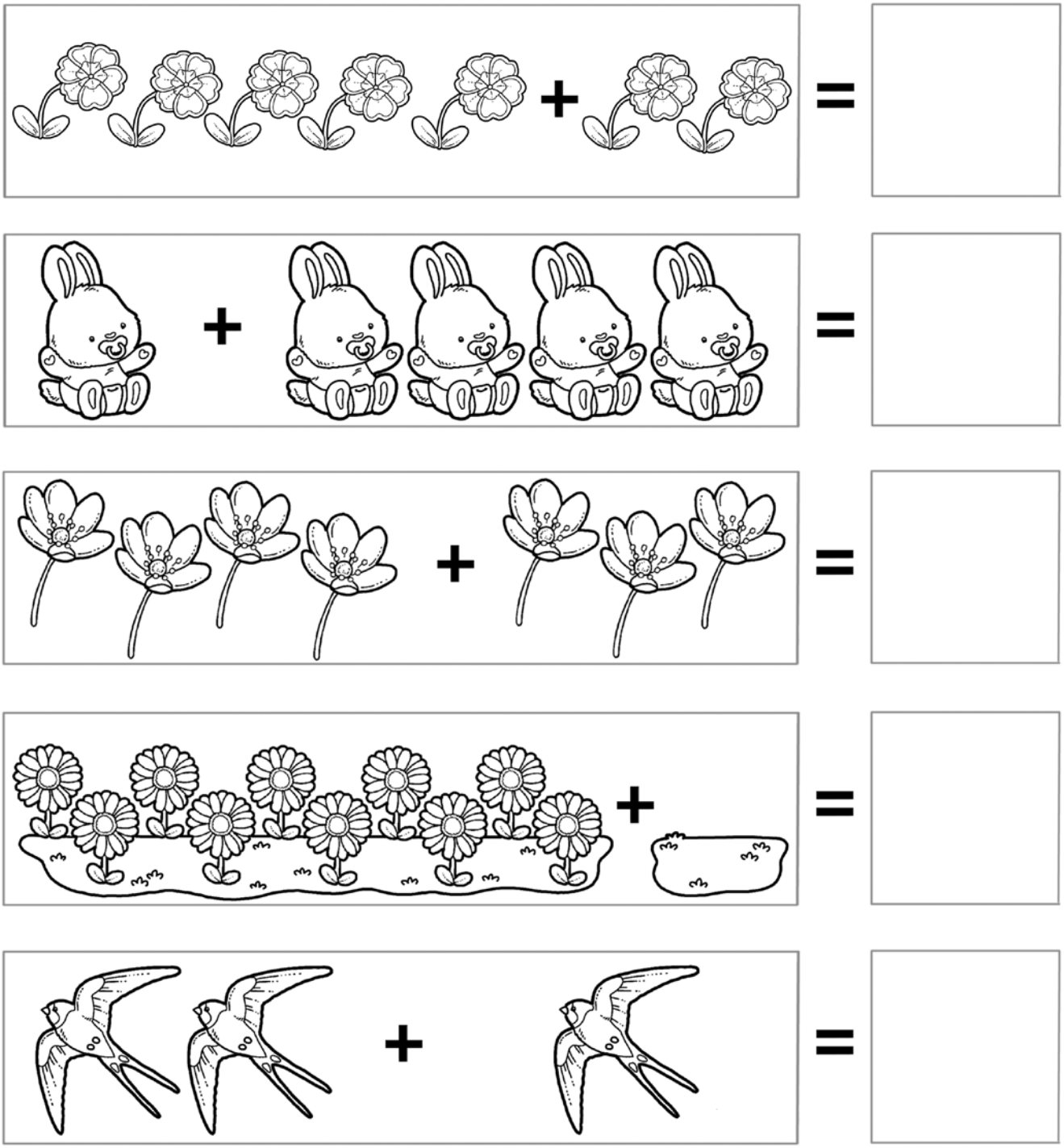

Zapisz w kwadratowym polu liczbę, która stanowi wynik dodawania.

Copyright©SuperKid.pl